Name _____

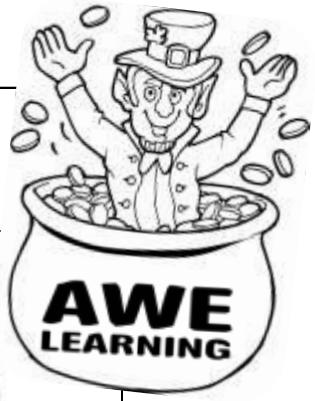

Color the shamrock below with the <u>larger</u> value.

1. 3 10	2. 12 9
3. 30 10	4. 5 15
5. 12 11	6. 1+ 9 2+3
7. 5+10 10	8. 12+3 1+5